3D shapes

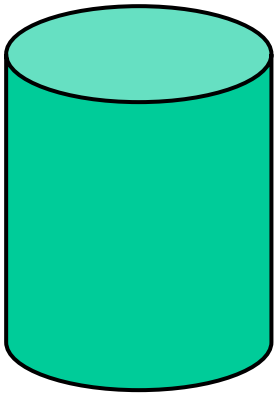

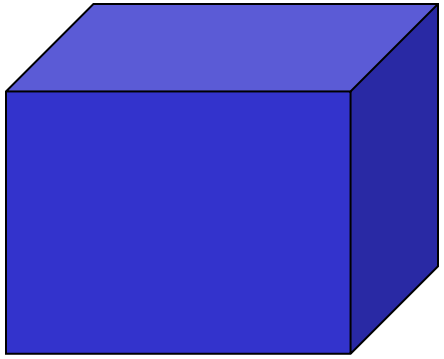

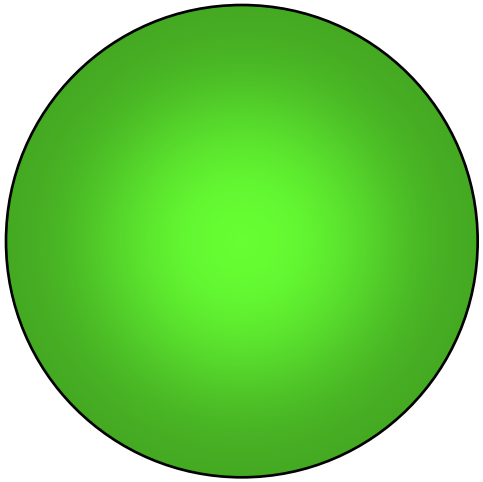

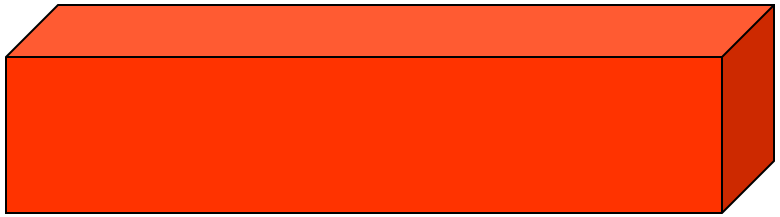

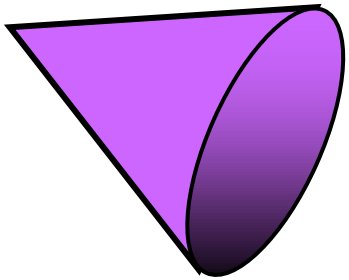

What shape am I?

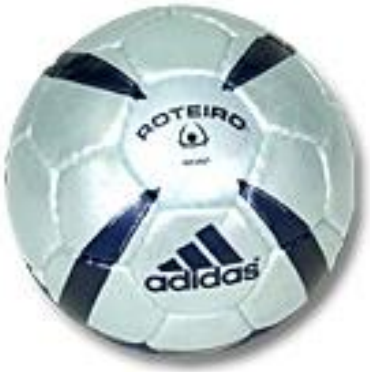

- I have no flat faces.
- I have no straight edges.
- I have just one curved face.

I am a ……?

Well Done!

I am a sphere!

What shape am I?

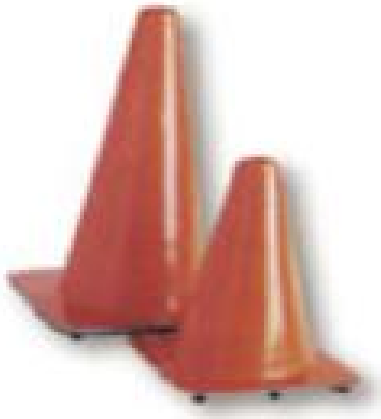

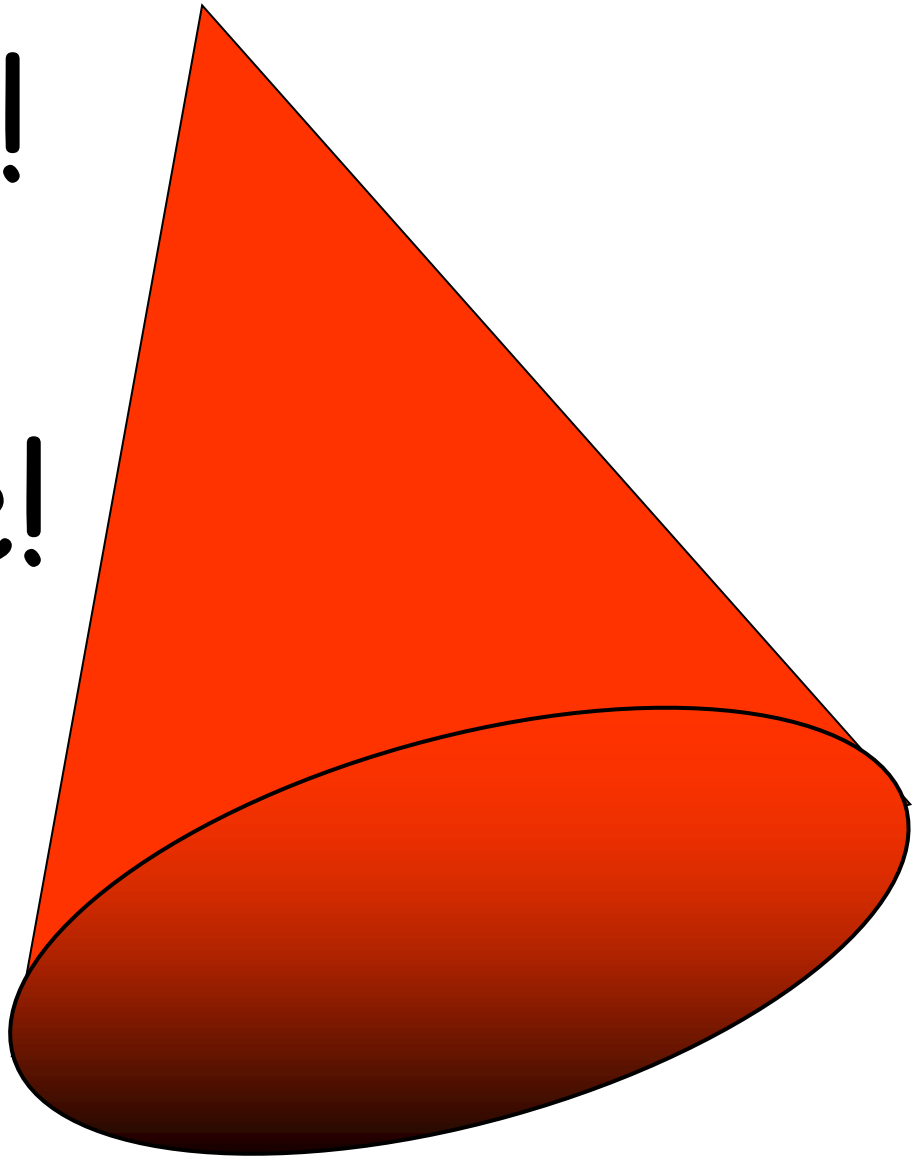

- I have one curved face.
- I have one flat face.
- My flat face is a circle.

I am a ……?

Great work!

I am a cone!

What shape am I?

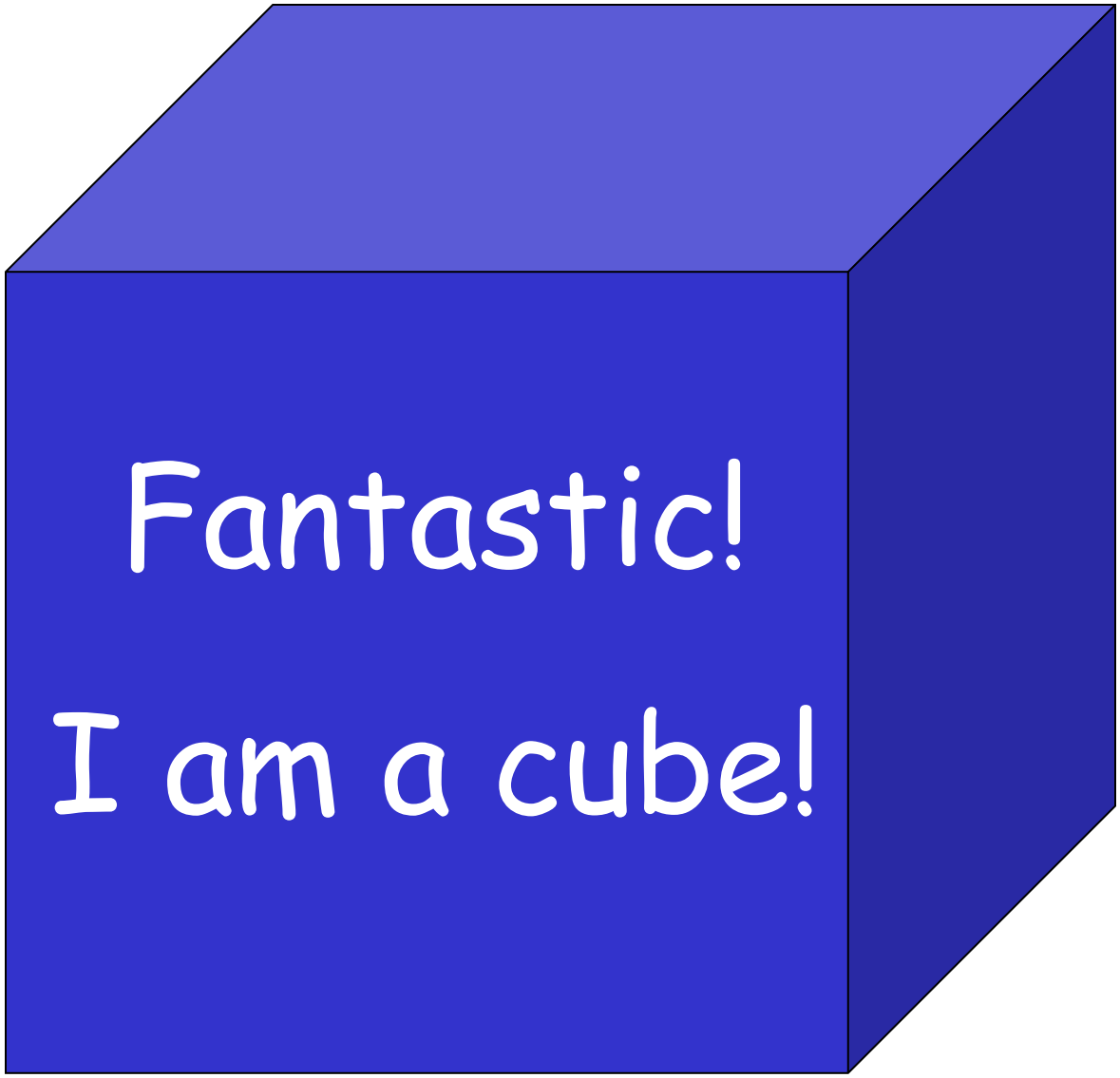

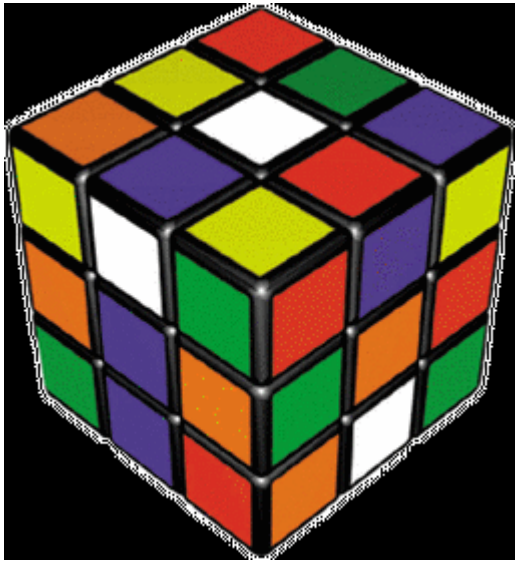

- I have 6 flat square faces
- I have 12 straight edges
- I have 8 corners.

I am a ……?

Fantastic!
I am a cube!

What shape am I?

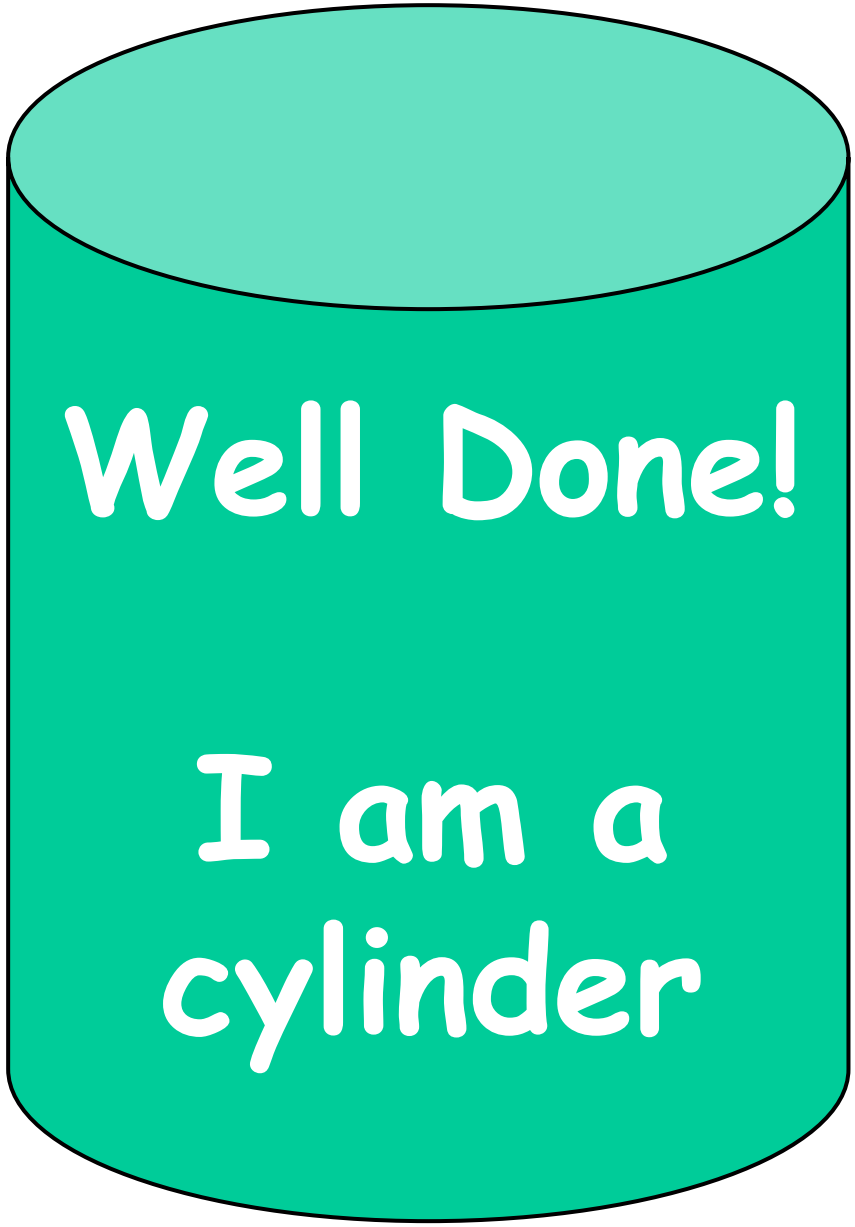

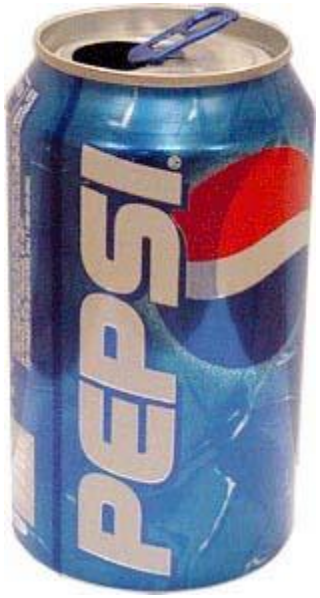

- I have one curved face

- I have 2 flat circular faces.

I am a ……?

Well Done!
I am a cylinder

PEPSI

What shape am I?

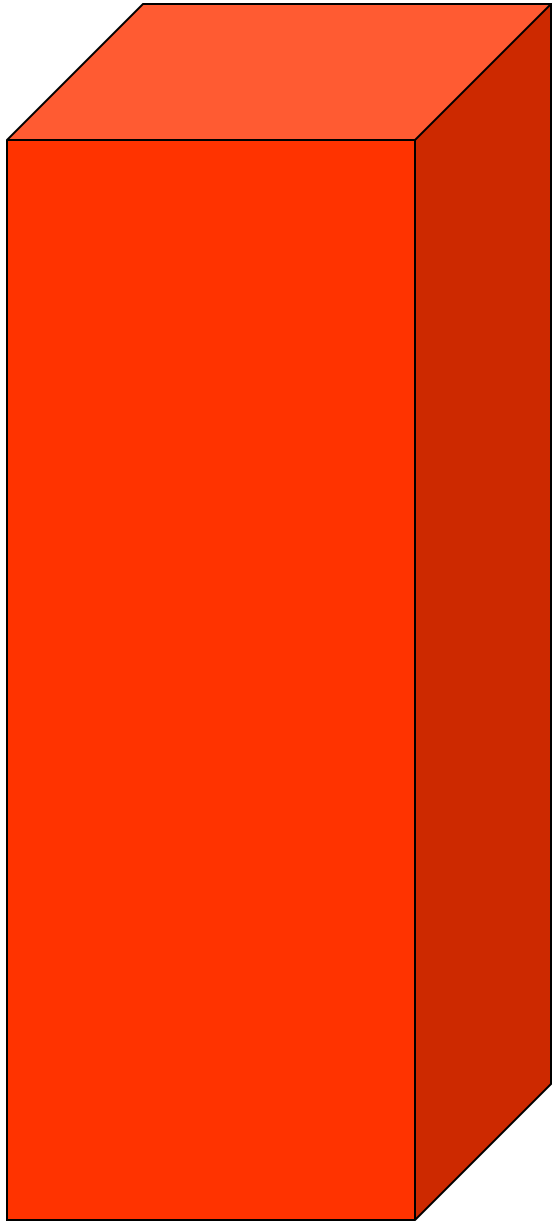

- I have 6 flat faces
- My faces are all rectangles (square or oblong)
- I have 12 straight edges and 8 corners.

I am a ……?

Brilliant!

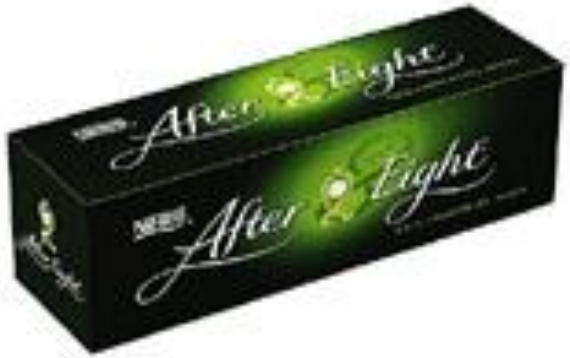

I am a cuboid!

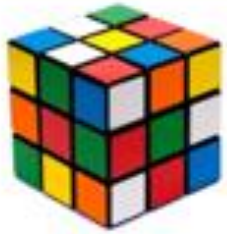

Vertices:

Edges:

Faces:

A Cube

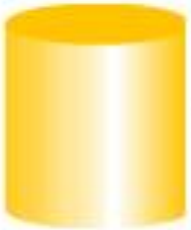

Vertices:

Edges:

Faces:

A Cylinder

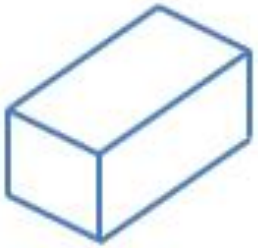

Vertices:

Edges:

Faces:

A Cuboid

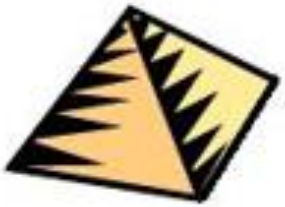

Vertices:

Edges:

Faces:

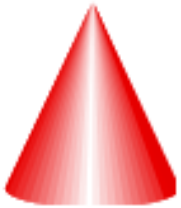

A Pyramid

Vertices:

Edges:

Faces:

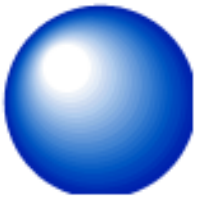

A Cone

Vertices:

Edges:

Faces:

A Sphere

Can you describe the properties of these 3D shapes?

Extension – find objects around the house and see what 3D shapes they are?